AQA

# A-level
# GEOGRAPHY

Paper 2 Human Geography

# Insert

This insert contains:

- Figures 2a and 2b for use with Question 1
- Figures 3a and 3b for use with Question 2
- Figure 5 for use with Question 3
- Figure 6 for use with Question 3
- Key for Figure 6
- Figures 7a and 7b for use with Question 4
- Figures 8a, 8b and 8c for use with Question 4
- Figures 10a and 10b for use with Question 5

**Figure 2a – percentage breakdown of main tourist activities for visitors to Antarctica in 2016–17. In the 2016–17 season there were 44 202 visitors to Antarctica.**

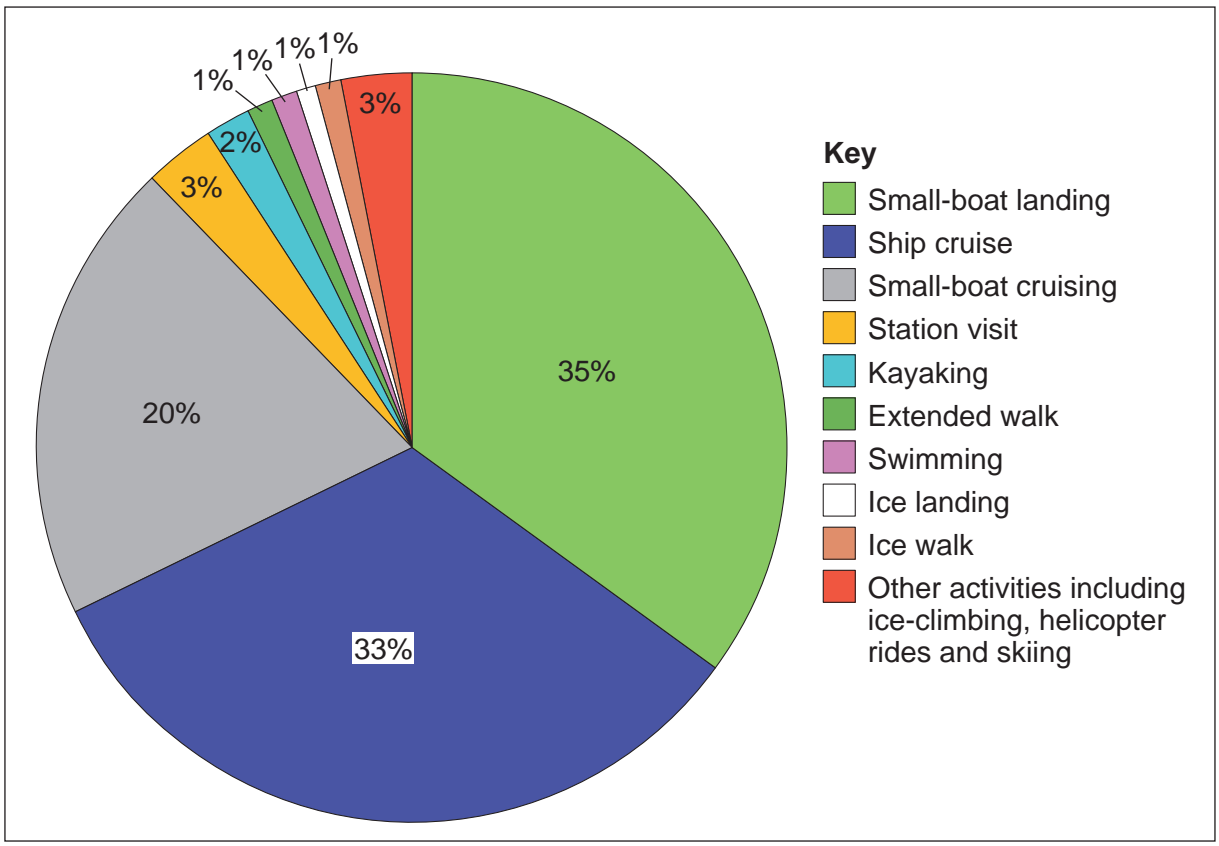

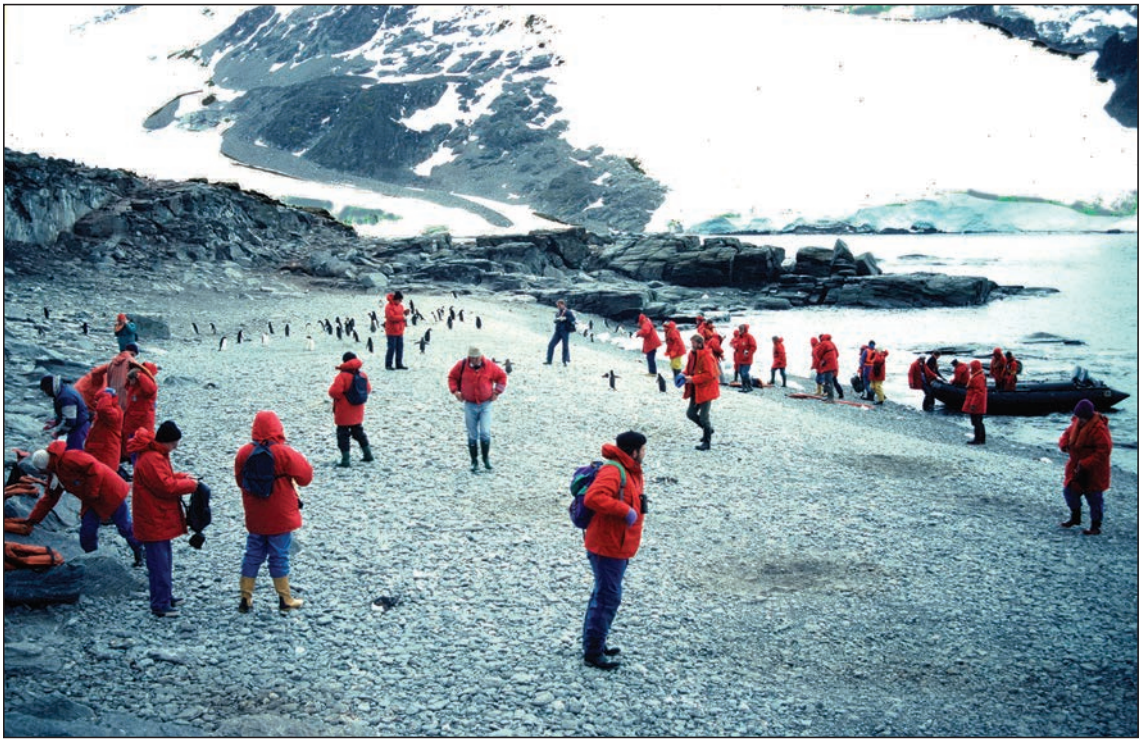

**Figure 2b – a small-boat landing party of tourists visiting a penguin colony on South Orkney Islands in Antarctica**

Turn over ▶

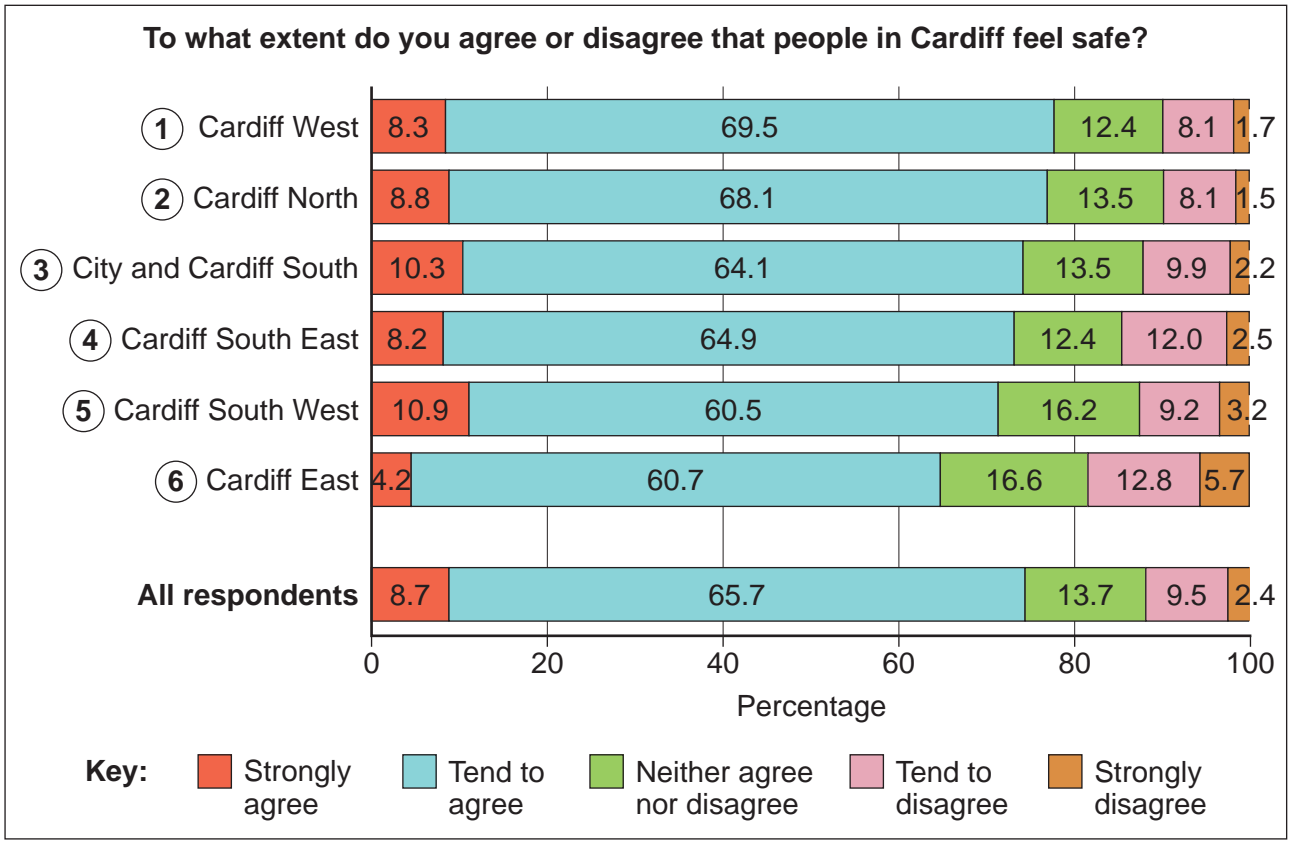

**Figure 3a – the results of a survey asking residents about their perception of safety in Cardiff in 2016**

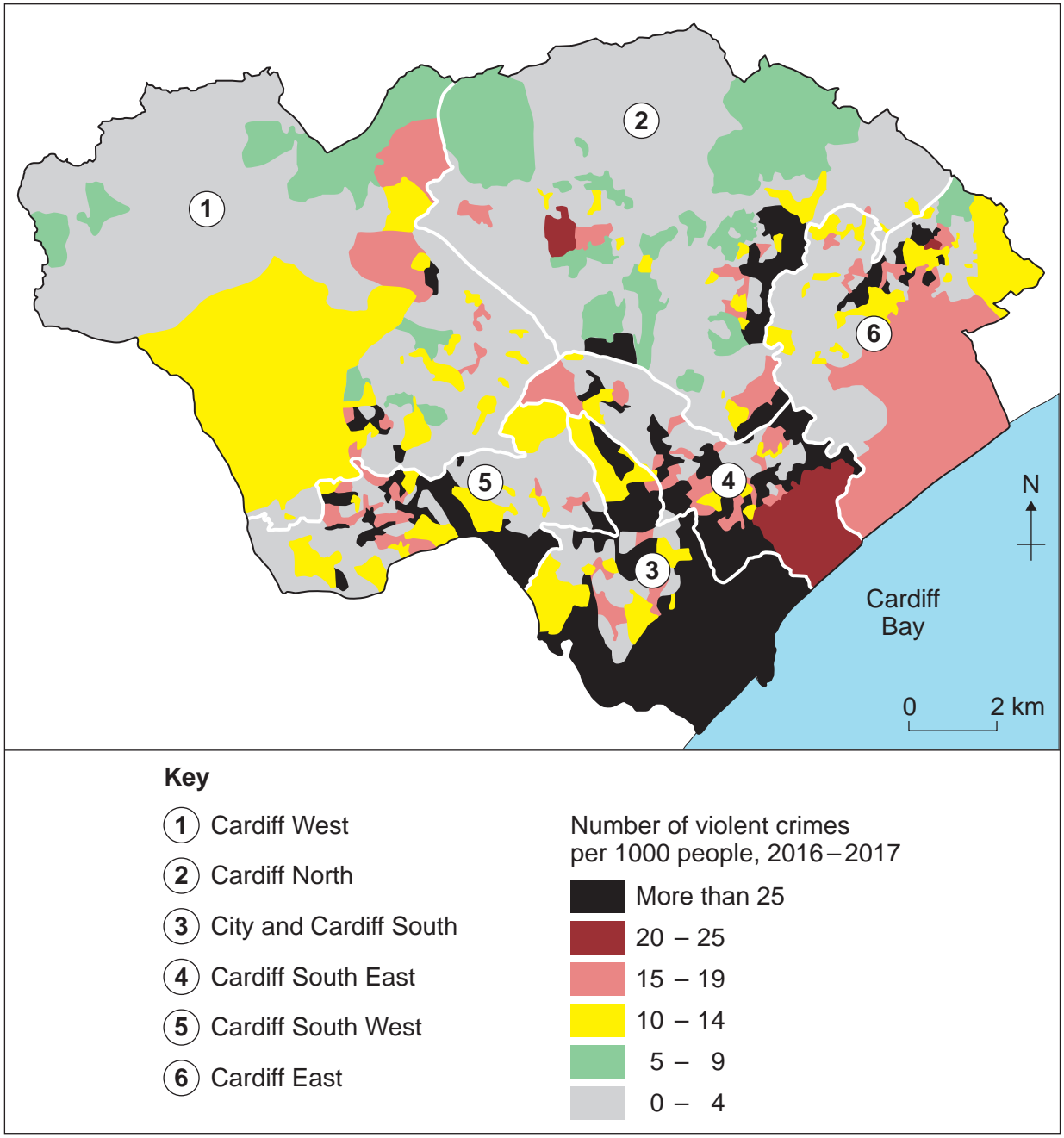

**Figure 3b – the incidence of violent crime in Cardiff in 2016**

Turn over ▶

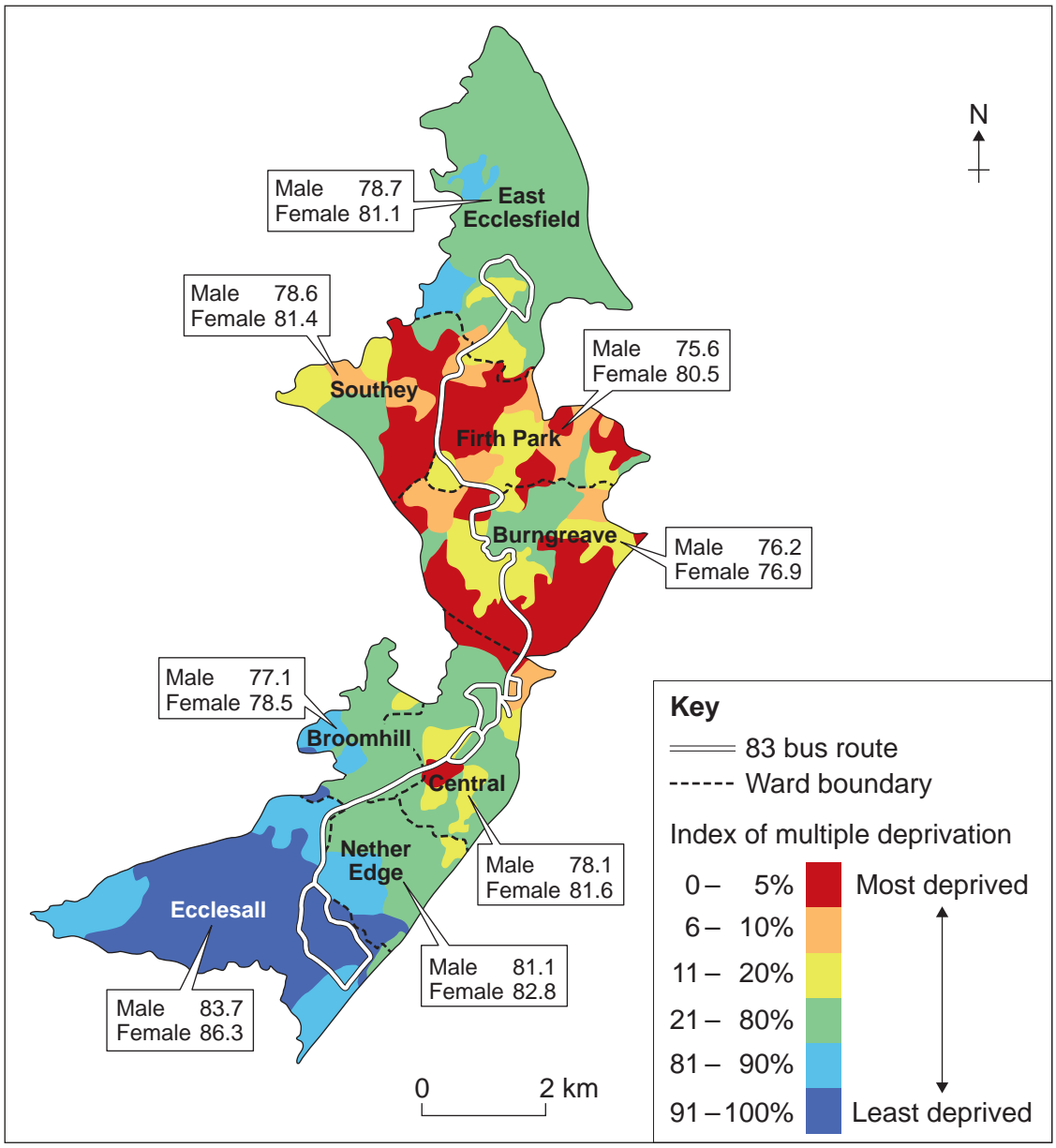

**Figure 5 – the change in life expectancy along the number 83 bus route in Sheffield, a city in the UK. The index of multiple deprivation is also shown on the map.**

Note: The life expectancy data provided is the average for each ward.

**There are no resources printed on this page**

**Turn over for the next figure**

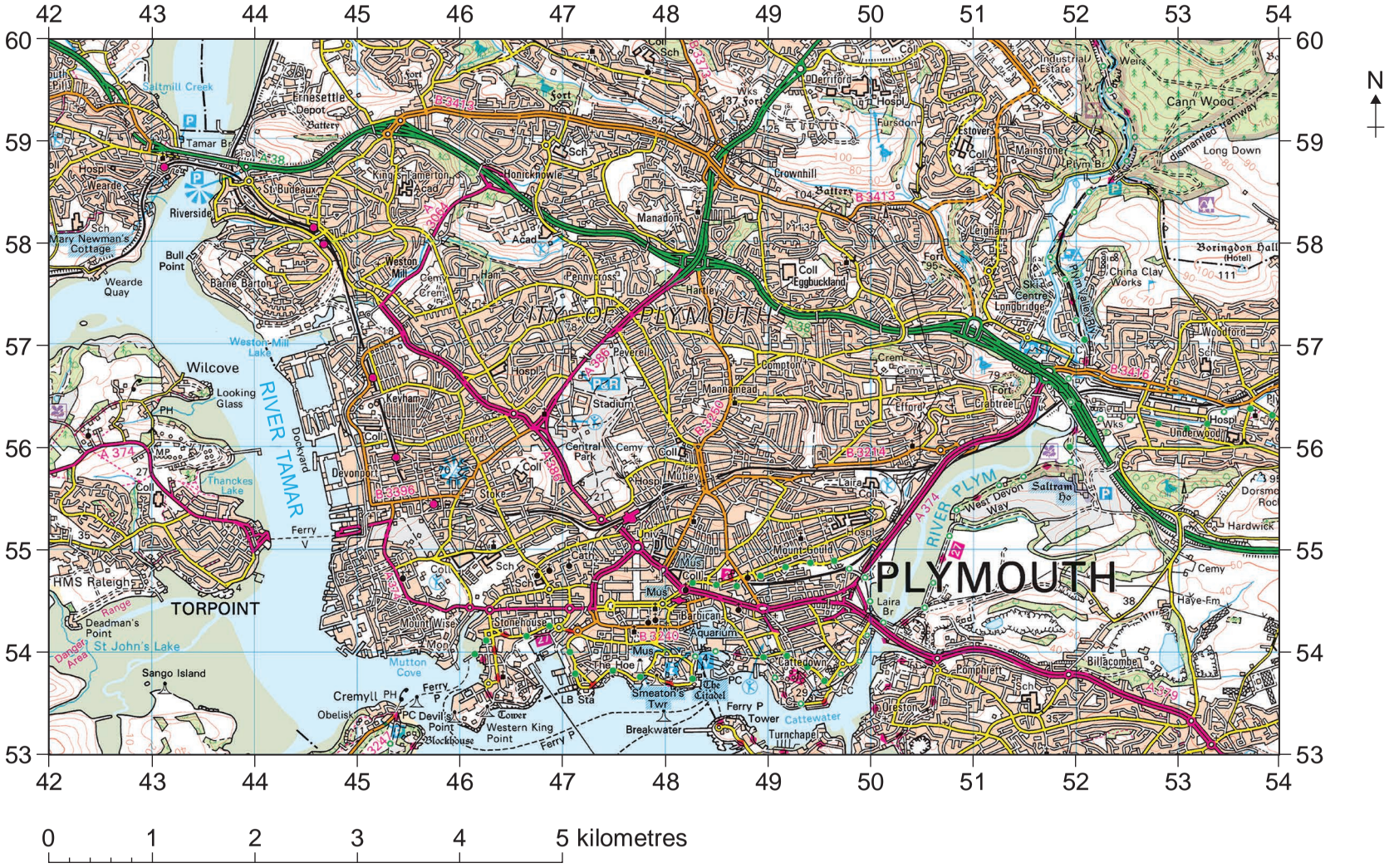

**Figure 6 – an OS map extract of Plymouth, a city on the south west coast of England**

N
PLYMOUTH
TORPOINT
RIVER TAMAR
RIVER PLYM
CITY OF PLYMOUTH
Wilcove
HMS Raleigh
Cann Wood
Long Down
Boringdon Hall (Hotel)
Saltmill Creek
Tamar Br
Riverside
Mary Newman's Cottage
Wearde Quay
Bull Point
Weston-Mill Lake
Looking Glass
Thanckes Lake
Deadman's Point
St John's Lake
Sango Island
Mutton Cove
Cremyll PH
Devil's Point
Western King Point
Mount Wise
Stonehouse
Devonport
Stoke
Keyham
Central Park
Stadium
Mutley
Mount Gould
Laira
Barbican
Aquarium
The Hoe
Smeaton's Twr
The Citadel
Breakwater
Cattedown
Turnchapel
Cattewater
Pomphlett
Billacombe
Oreston
Hardwick
Underwood
Woodford
Crownhill
Manadon
Honicknowle
Tamerton
Estovers
Mainstone
Leigham
Longbridge
Ham
Pennycross
Hartley
Peverell
Compton
Mannamead
Efford
Crabtree
Derriford
Industrial Estate
Weir
China Clay Works
Ski Centre
Saltram Ho
West Devon Way
Haye Fm
Dockyard
Ferry
Range
Danger Area
Obelisk
Tower
Blockhouse
LB Sta
Coll
Sch
Hospl
Cemy
Crem
Fort
Mus
Univ
Cath
Wks
Pl
Ho
Fm
Acad
Sort
Bty
Ham
Pk
Gdns
Mp
PH
P
A 374
A 38
A 386
A 3064
B 3413
B 3416
B 3414
B 3396
B 3248
B 3249
B 3419
B 3418
B 3419
B 3249
B 3248
B 3396
B 3414
B 3416
B 3413

## Key for Figure 6, the OS map extract

### ROADS AND PATHS

Not necessarily rights of way

Junction number
Service area
Elevated
M1
Motorway (dual carriageway)

Unfenced
A 470
Dual carriageway
Primary Route (recommended through route)

A 493
Footbridge
Main road

Road under construction

B 4518
Secondary road

A 855
Bridge
B 885
Narrow road with passing places

Road generally more than 4m wide

Road generally less than 4m wide

Path / Other road, drive or track

Gradient: steeper than 20% (1 in 5), 14% to 20% (1 in 7 to 1 in 5)

Gates, Road tunnel

Ferry P
Ferry V
Ferry (passenger), Ferry (vehicle)

### TOURIST INFORMATION

Camp site / caravan site
Garden
Golf course or links
Information centre (all year / seasonal)
Nature reserve
Parking, Park and ride (all year / seasonal)
Picnic site
Recreation / leisure / sports centre
Selected places of tourist interest
Telephone, public / roadside assistance
Viewpoint
Visitor centre
Walks / Trails
World Heritage site or area
Youth hostel

### RAILWAYS

Track multiple or single
Track under construction
Siding
Tunnel, cuttings
Light rapid transit system, narrow gauge or tramway
Bridges, footbridge
Level crossing
Viaduct, embankment
Station, (a) principal
Light rapid transit system station

### WATER FEATURES

Marsh or salting
Towpath
Lock
Slopes
Cliff
Shingle
Aqueduct
Canal
Ford
Beacon
Flat rock
Lighthouse (in use)
Sand Dunes
Lighthouse (disused)
Weir
Normal tidal limit
Low water mark
Lake
Footbridge
Bridge
Mud
High water mark
Canal (dry)

### HEIGHTS

1 metre = 3·2808 feet

50 — Contours are at 10 metres vertical interval

·144 — Heights are to the nearest metre above mean sea level

Where two heights are shown the first height is to the base of the triangulation pillar and the second (in brackets) to the highest natural point of the hill

### ROCK FEATURES

Outcrop
650
Cliff
600
Scree

### PUBLIC RIGHTS OF WAY

Footpath
Bridleway
Restricted byway
Byway open to all traffic

The symbols show the defined route so far as the scale of mapping will allow.

The representation on this map of any other road, track or path is no evidence of the existence of a right of way. Not shown on maps of Scotland

Danger Area — Firing and Test Ranges in the area. Danger! Observe warning notices.

### OTHER PUBLIC ACCESS

Other route with public access (not normally shown in urban areas). Alignments are based on the best information available. These routes are not shown on maps of Scotland.

On-road cycle route
Traffic-free cycle route
National Cycle Network number
Regional Cycle Network number
National Trail, European Long Distance Path, Long Distance Route, selected Recreational Routes

### LAND FEATURES

Electricity transmission line (pylons shown at standard spacing)
Pipe line (arrow indicates direction of flow)
ruin
Buildings
Important building (selected)
Bus or coach station
Current or former place of worship — with tower; with spire, minaret or dome
Place of worship
Glass structure
Heliport
Triangulation pillar
Mast
Wind pump, wind turbine
Windmill with or without sails
Graticule intersection at 5' intervals
Cutting, embankment
Landfill site or slag/spoil heap
Coniferous wood
Non-coniferous wood
Mixed wood
Orchard
Park or ornamental ground
Forestry Commission land
National Trust (always open / limited access, observe local signs)
National Trust for Scotland (always open / limited access, observe local signs)

### BOUNDARIES

National
District
County, Unitary Authority, Metropolitan District or London Borough
National Park

### ANTIQUITIES

Site of antiquity
Battlefield (with date)
Visible earthwork
VILLA — Roman
Castle — Non-Roman

### ABBREVIATIONS

| | | | |
|---|---|---|---|
| Br | Bridge | MS | Milestone |
| Cemy | Cemetery | Mus | Museum |
| CG | Cattle grid | P | Post office |
| CH | Clubhouse | PC | Public convenience (in rural areas) |
| Fm | Farm | PH | Public house |
| Ho | House | Sch | School |
| MP | Milepost | TH | Town Hall, Guildhall or equivalent |

Turn over ▶

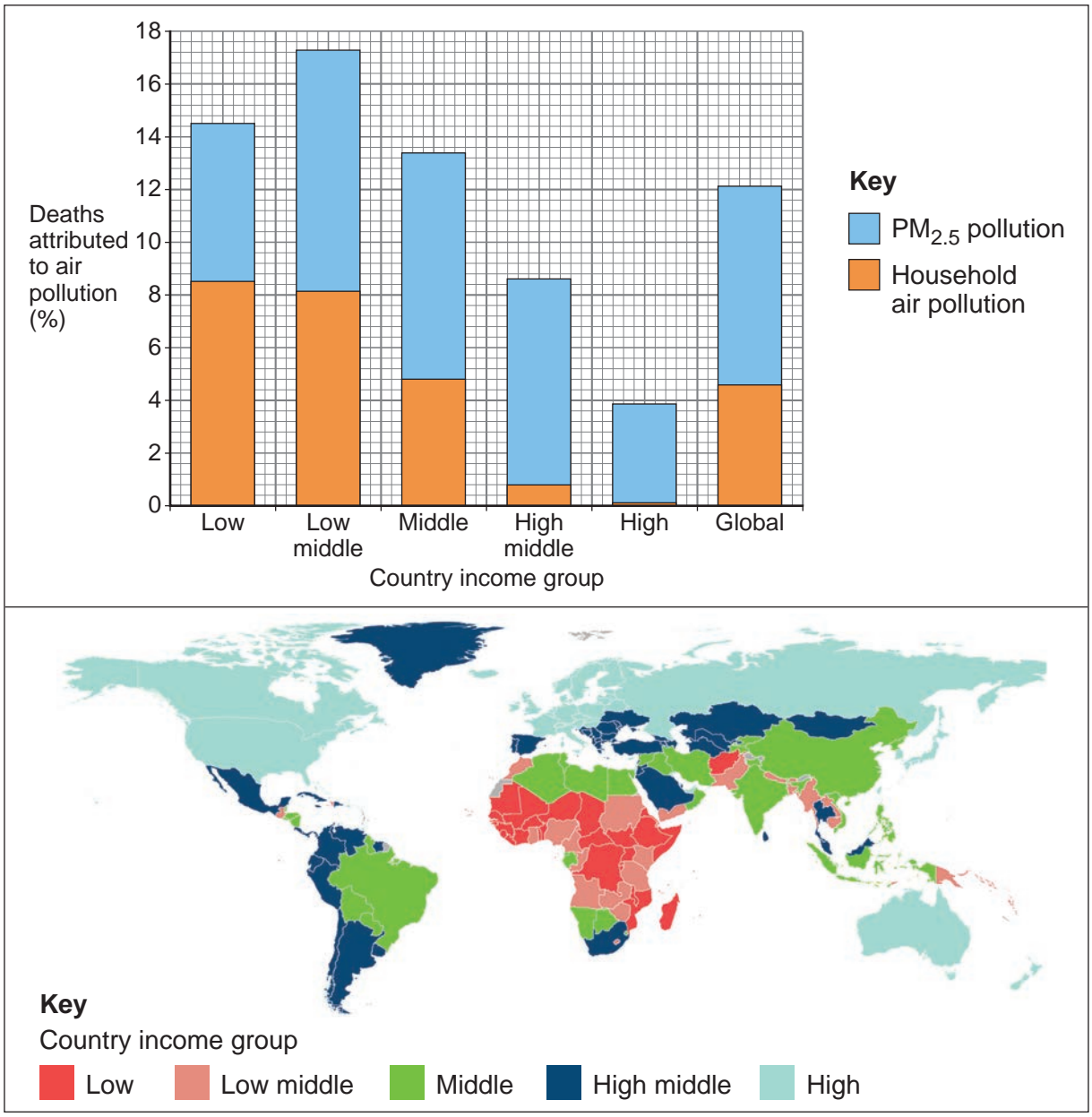

**Figure 7a – deaths attributed to air pollution by country income groups in 2016**

Note: $PM_{2.5}$ refers to fine particles with diameters less than 2.5 micrometers.

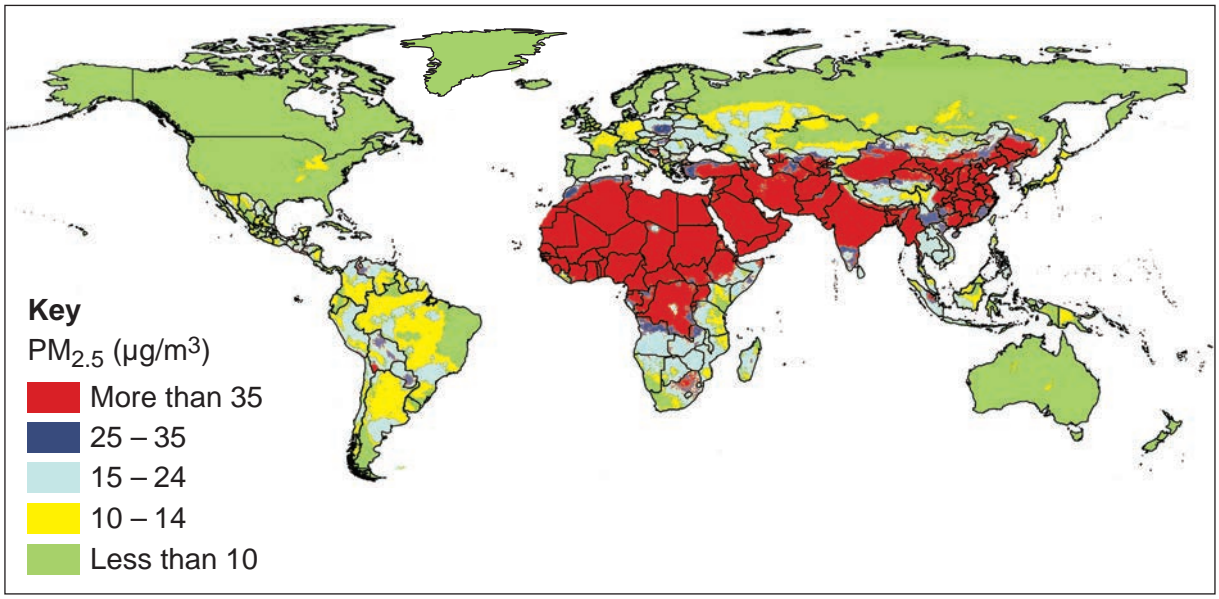

**Figure 7b – the global distribution of the concentration of $PM_{2.5}$ atmospheric pollution in 2016**

Note: The WHO Guideline for healthy air is less than 10 $PM_{2.5}$

Turn over ▶

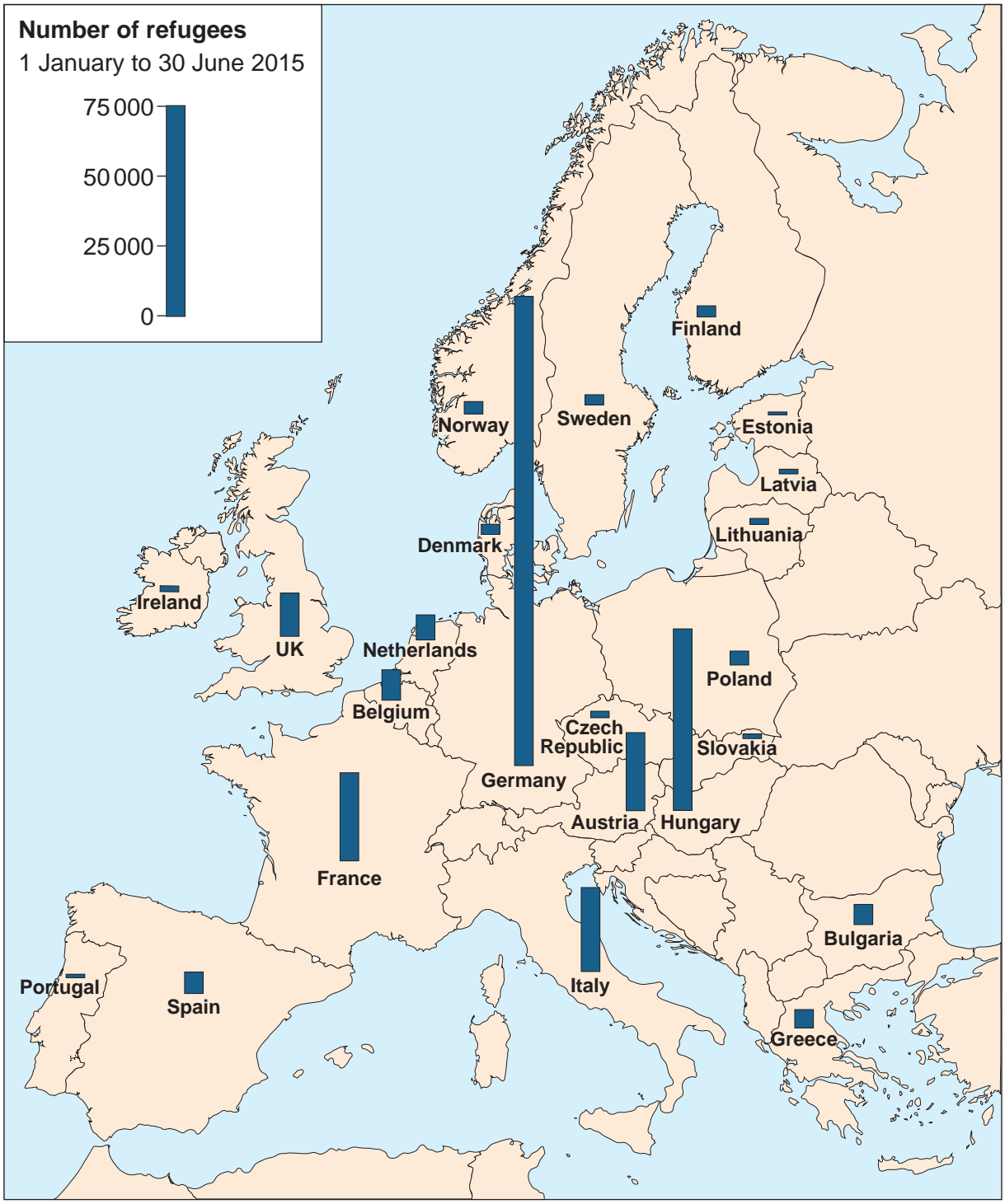

**Figure 8a – the number of refugees received by selected European countries from 1 January to 30 June 2015**

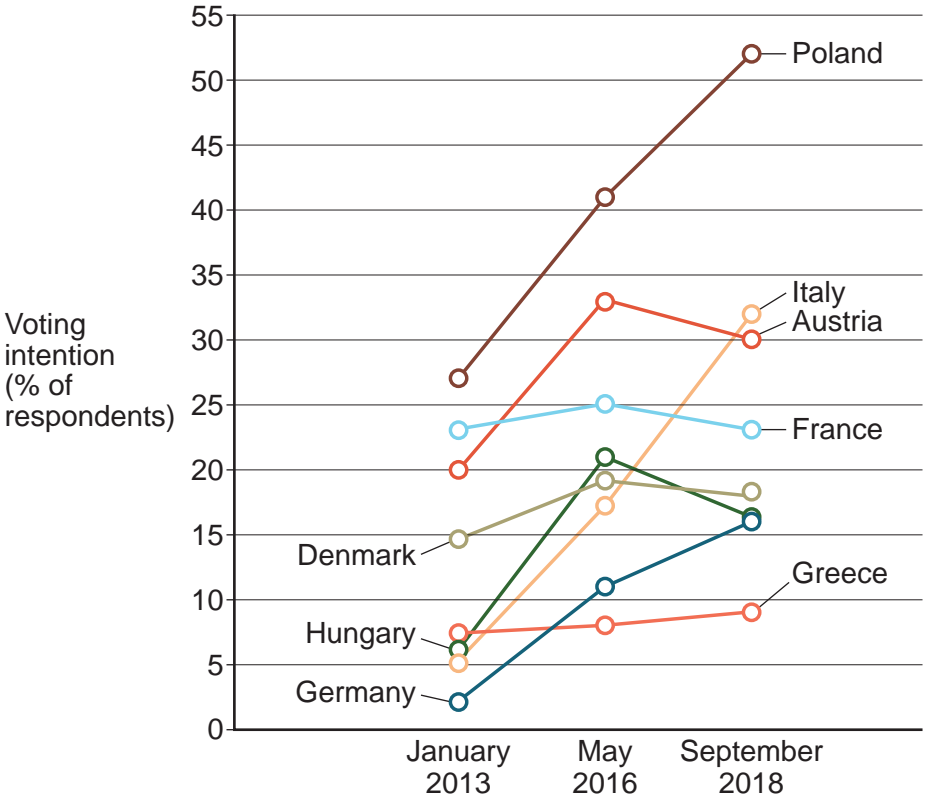

**Figure 8b – the rise of anti-immigration parties in selected European countries between 2013 and 2018**

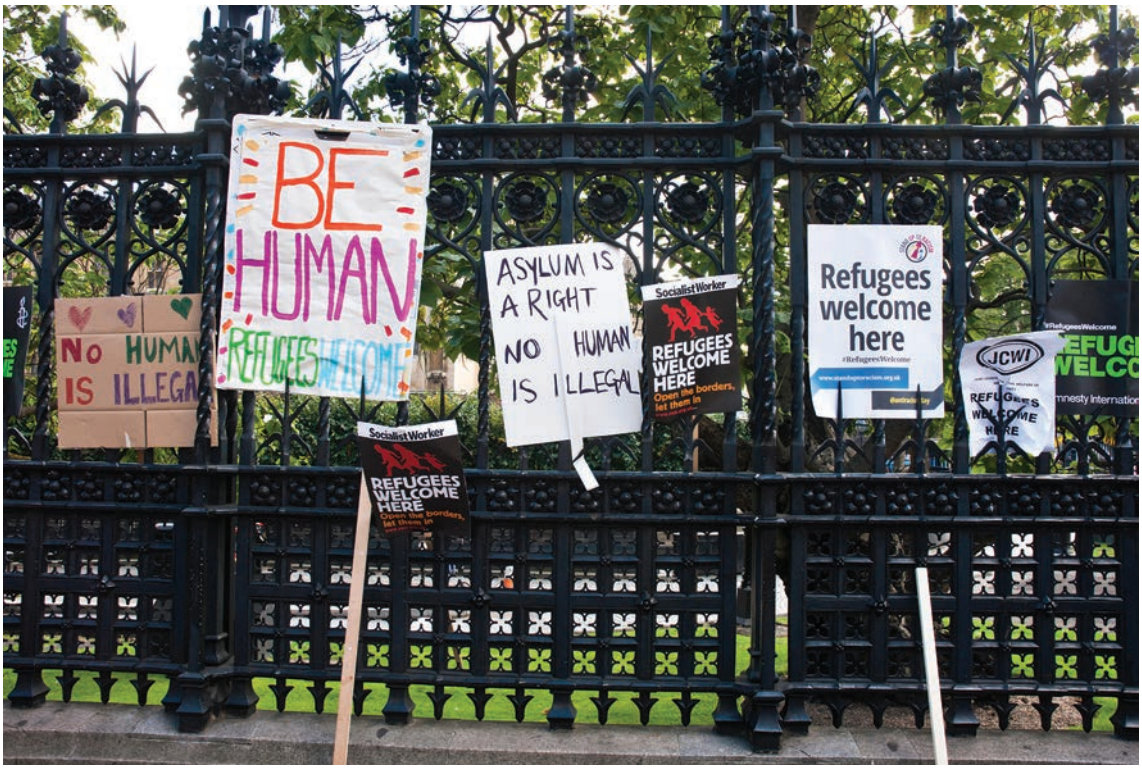

**Figure 8c – placards used at a 'Refugees welcome here' march in London held in 2016**

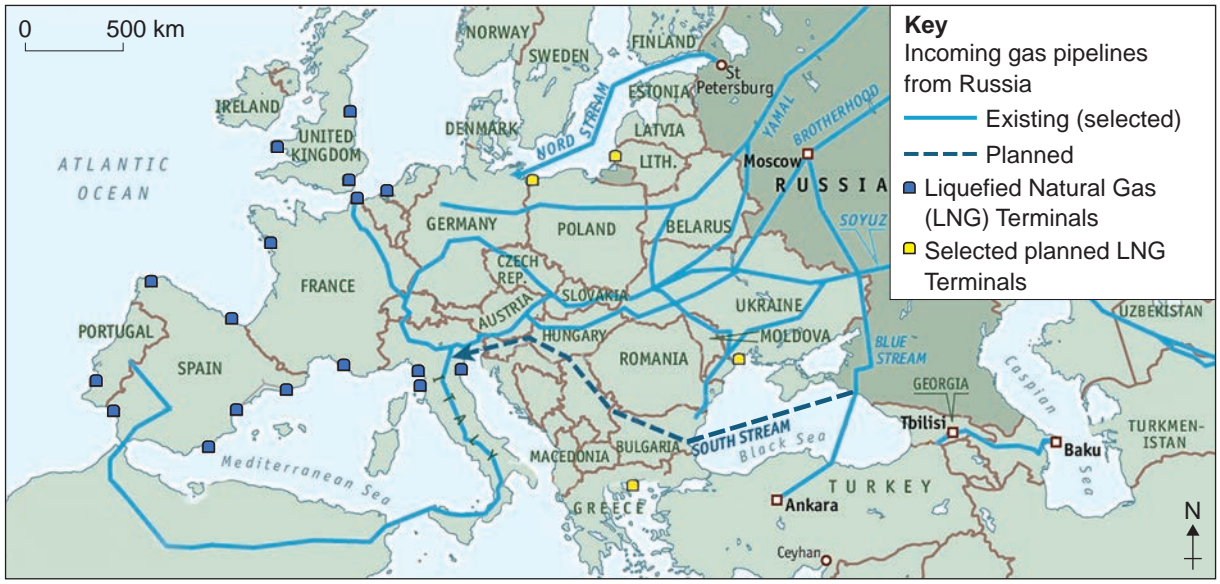

**Figure 10a – selected gas pipelines and liquefied natural gas terminals in Europe in 2014**

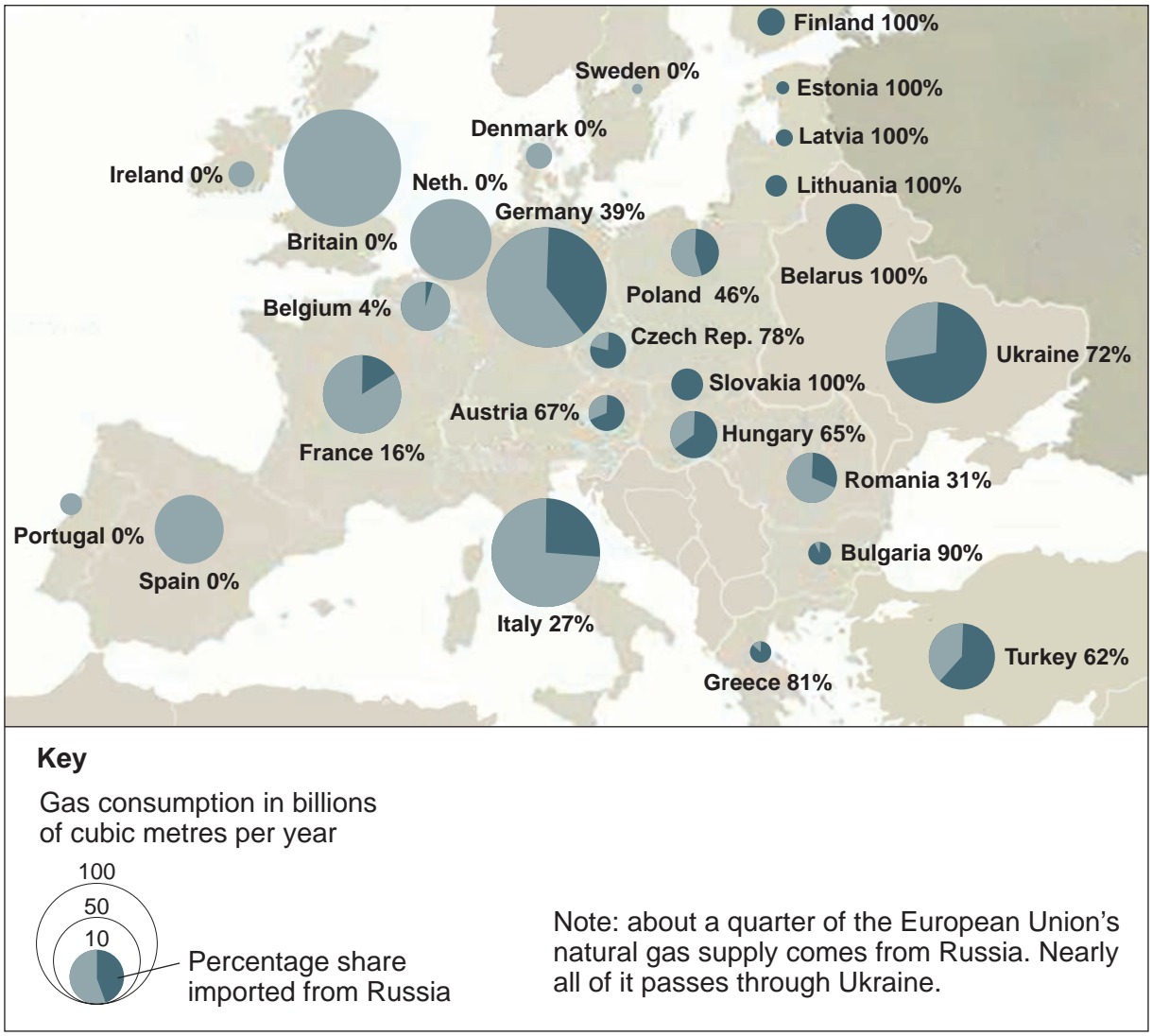

**Figure 10b – gas consumption and the level of dependence on Russian gas in 2014**

Note: about a quarter of the European Union's natural gas supply comes from Russia. Nearly all of it passes through Ukraine.

**END OF SOURCES**

**There are no resources printed on this page**

**Copyright information**

For confidentiality purposes, all acknowledgements of third-party copyright material are published in a separate booklet. This booklet is published after each live examination series and is available for free download from www.aqa.org.uk.

Permission to reproduce all copyright material has been applied for. In some cases, efforts to contact copyright-holders may have been unsuccessful and AQA will be happy to rectify any omissions of acknowledgements. If you have any queries please contact the Copyright Team.

Copyright © 2020 AQA and its licensors. All rights reserved.