Revisionstation

SD

Supply and Demand

Tricky Topics
REVISIONSTATION

Answers

Answers

Answer to Supply and Demand (Price) practice question A on page 5

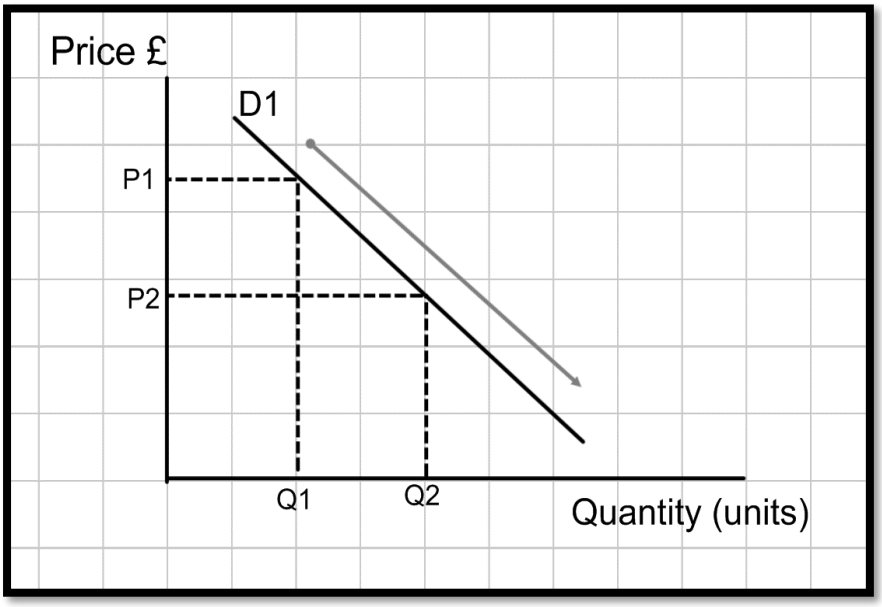

Draw the demand curve if the price falls

Answer to Supply and Demand (Price) practice question B on page 5

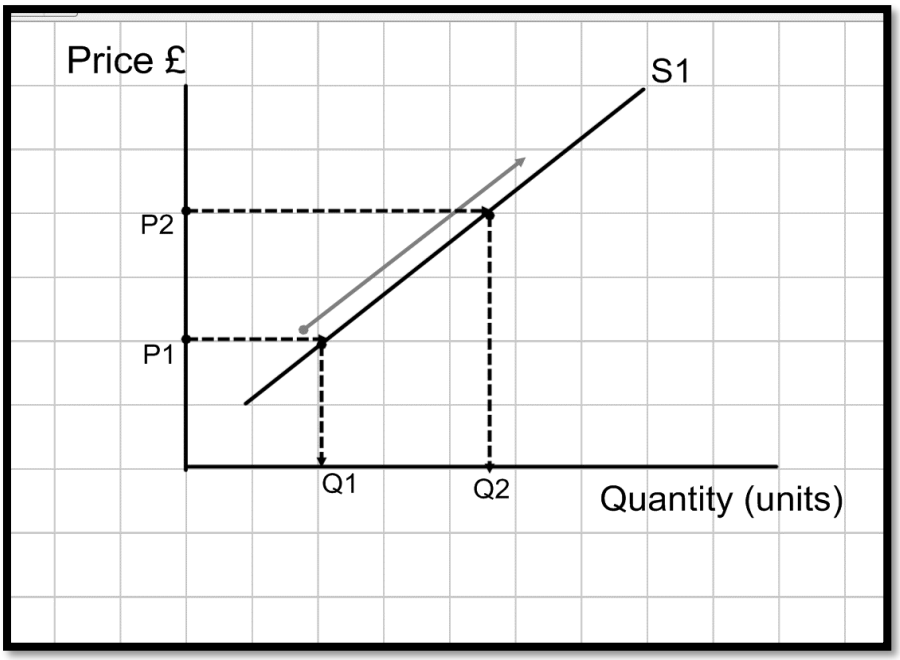

Draw the supply curve if the price rises

Supply and Demand (Price) practice question C on page 6

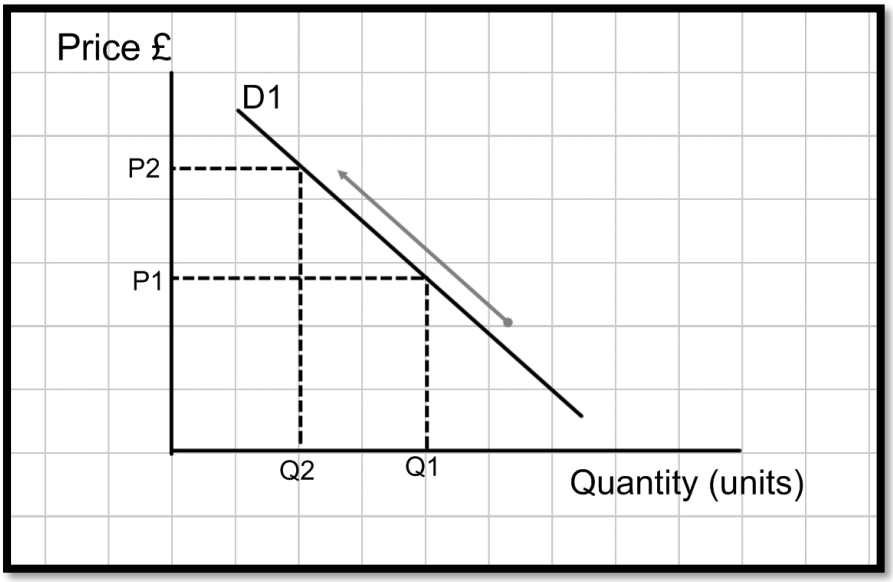

Draw the demand curve if the price rises

Supply and Demand (Price) practice question D on page 6

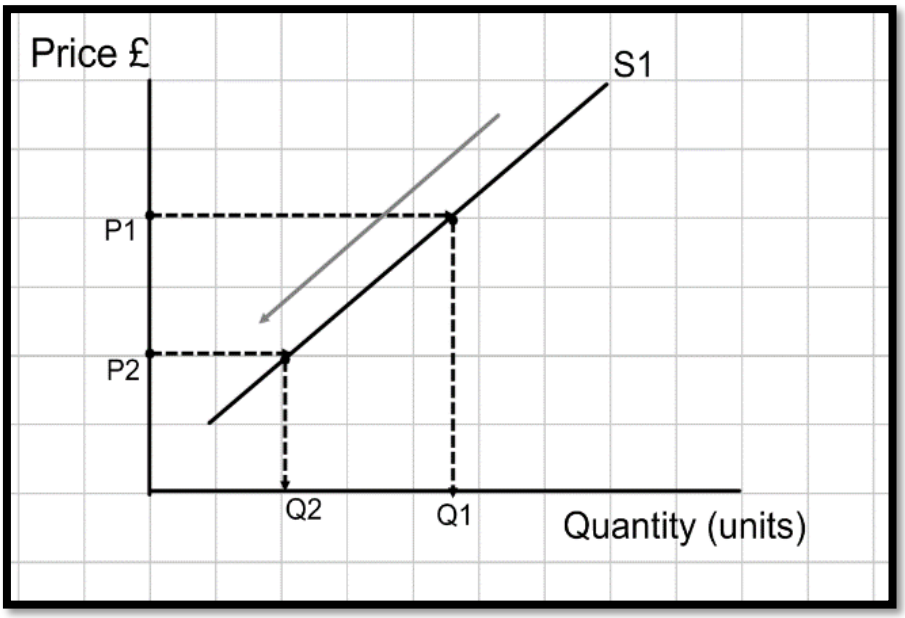

Draw the supply curve if the price falls

Answer to example question 1 on page 10

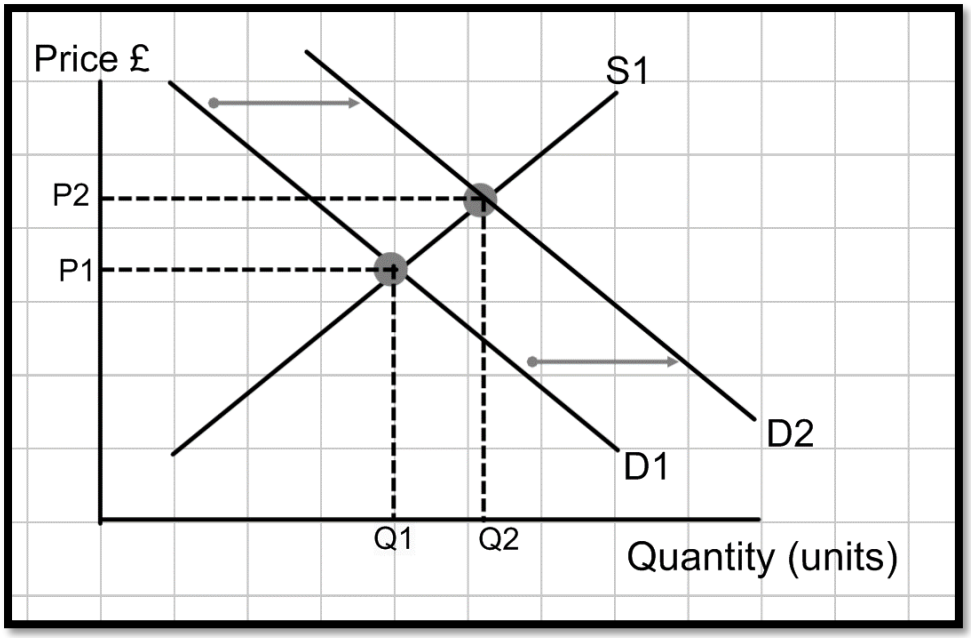

Answer to example question 2 on page 11

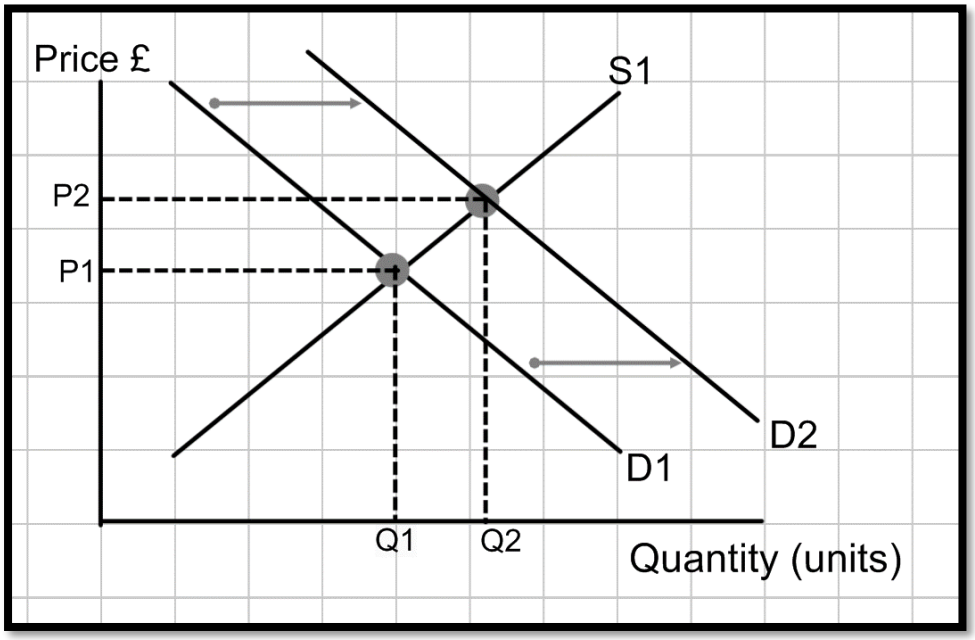

Answer to example question 3 on page 12

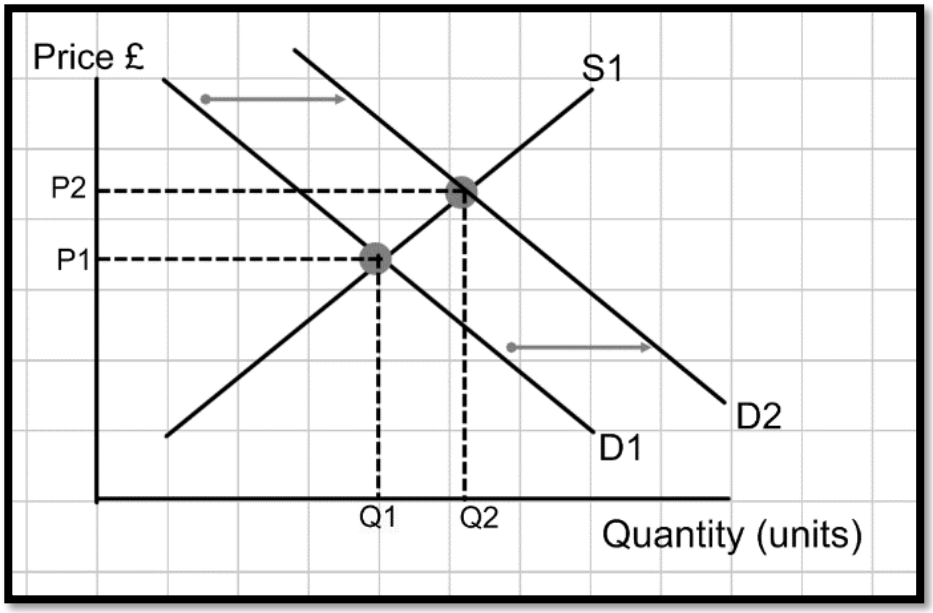

Answer to example question 4 on page 13

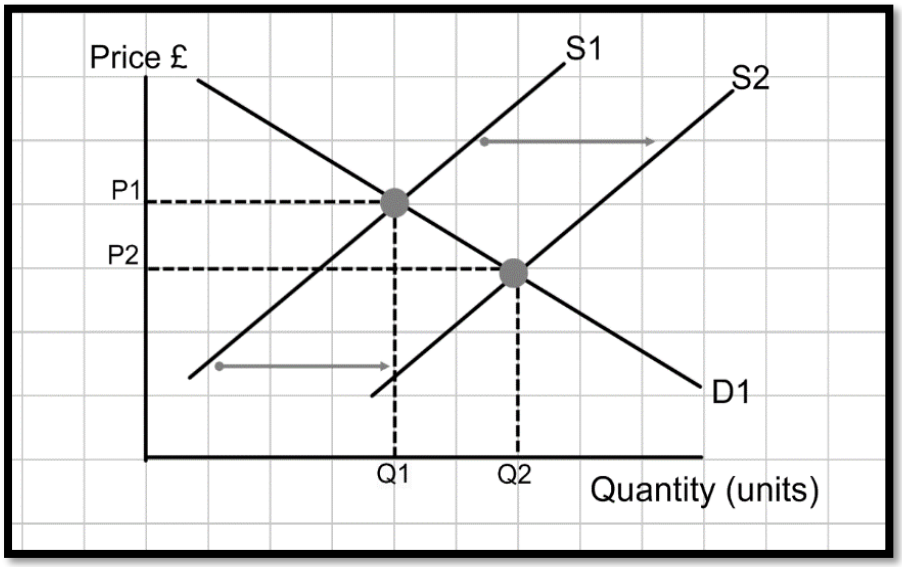

Answer to example question 5 on page 14

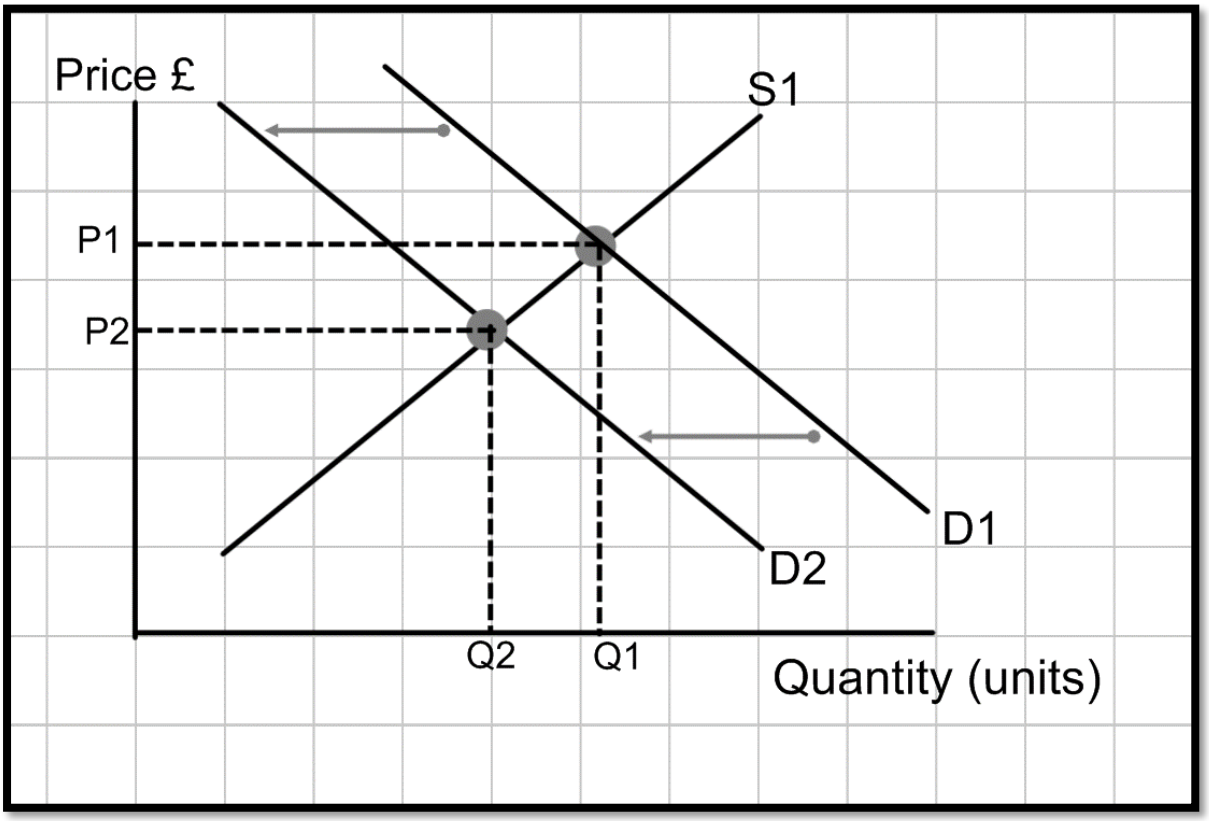